Differentiation from first principles

mc-TY-firstppls-2009-1

In order to master the techniques explained here it is vital that you undertake plenty of practice exercises so that they become second nature.

After reading this text, and/or viewing the video tutorial on this topic, you should be able to:

- understand the process involved in differentiating from first principles
- differentiate some simple functions from first principles

Contents

1. Introduction 2

2. Differentiating a linear function 2

3. Differentiation from first principles of some simple curves 3

© **math**centre 2009

1. Introduction

In this unit we look at how to differentiate very simple functions from first principles. We begin by looking at the straight line.

2. Differentiating a linear function

A straight line has a constant gradient, or in other words, the rate of change of y with respect to x is a constant.

Example

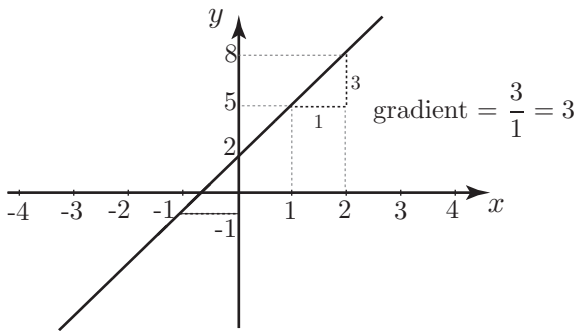

Figure 1. A graph of the straight line $y = 3x + 2$.

Consider the straight line $y = 3x + 2$ shown in Figure 1.

We can calculate the gradient of this line as follows. We take two points and calculate the change in y divided by the change in x.

When x changes from -1 to 0, y changes from -1 to 2, and so

$$\text{the gradient } = \frac{2-(-1)}{0-(-1)} = \frac{3}{1} = 3$$

No matter which pair of points we choose the value of the gradient is always 3.

Values of the function $y = 3x + 2$ are shown in Table 1.

x	-3	-2	-1	0	1	2	3
$3x$	-9	-6	-3	0	3	6	9
2	2	2	2	2	2	2	2
$y = 3x + 2$	-7	-4	-1	2	5	8	11

Table 1: Table of values of $y = 3x + 2$

Look at the table of values and note that for every unit increase in x we always get an increase of 3 units in y. In other words, y increases as a rate of 3 units, for every unit increase in x. We say that "the rate of change of y with respect to x is 3".

Observe that the gradient of the straight line is the same as the rate of change of y with respect to x.

 © mathcentre 2009

Key Point

For a straight line:

the rate of change of y with respect to x is the same as **the gradient** of the line.

3. Differentiation from first principles of some simple curves

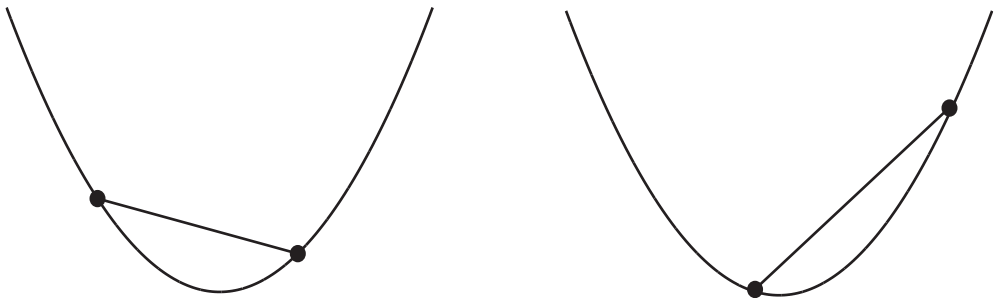

Figure 2. Joining different pairs of points on a curve produces lines with different gradientsV

For any curve it is clear that if we choose two points and join them, this produces a straight line. For different pairs of points we will get different lines, with very different gradients. We illustrate this in Figure 2.

Consider a specific example:

Suppose we look at $y = x^2$. Table 2 gives values of this function:

x	-3	-2	-1	0	1	2	3
$y = x^2$	9	4	1	0	1	4	9

Table 2: values of $y = x^2$

Note that as x increases by one unit, from -3 to -2, the value of y decreases from 9 to 4. It has reduced by 5 units. But when x increases from -2 to -1, y decreases from 4 to 1. It has reduced by 3. So even for a simple function like $y = x^2$ we see that y is not changing constantly with x. The rate of change of y with respect to x is not a constant.

Calculating the rate of change at a point

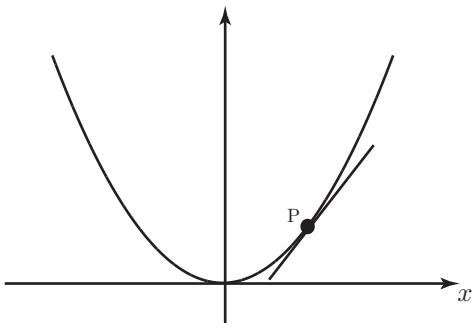

Figure 3. The rate of change at a point P is defined to be the gradient of the tangent at P.

We now explain how to calculate the rate of change at any point on a curve $y = f(x)$. This is defined to be the gradient of the tangent drawn at that point as shown in Figure 3.

 © mathcentre 2009

Key Point

The gradient of a curve $y = f(x)$ at a given point is defined to be the gradient of the tangent at that point.

We use this definition to calculate the gradient at any particular point.

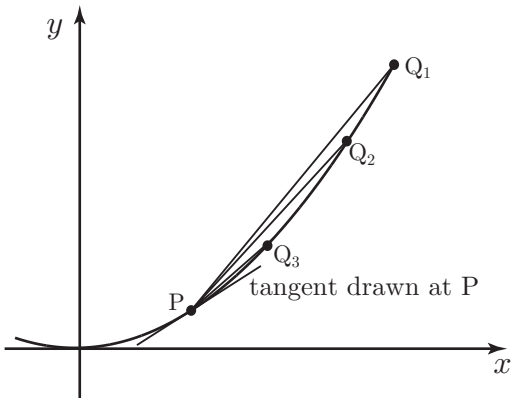

Figure 4. The lines through P and Q approach the tangent at P when Q is very close to P.

Consider Figure 4 which shows a fixed point P on a curve. We also show a sequence of points Q_1, $Q_2, \ldots$ getting closer and closer to P. We see that the lines from P to each of the Q's get nearer and nearer to becoming a tangent at P as the Q's get nearer to P.

So if we calculate the gradient of one of these lines, and let the point Q approach the point P along the curve, then the gradient of the line should approach the gradient of the tangent at P, and hence the gradient of the curve.

Example

We shall perform the calculation for the curve $y = x^2$ at the point, P, where $x = 3$.

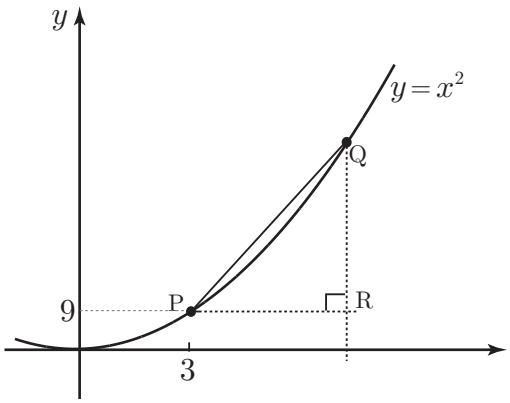

Figure 5. The graph of $y = x^2$. P is the point $(3, 9)$. Q is a nearby point.

Figure 5 shows the graph of $y = x^2$ with the point P marked. We choose a nearby point Q and join P and Q with a straight line. We will choose Q so that it is quite close to P. Point R is vertically below Q, at the same height as point P, so that $\triangle PQR$ is right-angled.

 © mathcentre 2009

Suppose we choose point Q so that $PR = 0.1$. The x coordinate of Q is then 3.1 and its y coordinate is 3.1^2. Knowing these values we can calculate the change in y divided by the change in x and hence the gradient of the line PQ.

$$\text{gradient of } PQ = \frac{QR}{PR} = \frac{3.1^2 - 3^2}{0.1} = 6.1$$

We can take the gradient of PQ as an approximation to the gradient of the tangent at P, and hence the rate of change of y with respect to x at the point P.

The gradient of PQ will be a better approximation if we take Q closer to P. Table 3 shows the effect of reducing PR successively, and recalculating the gradient.

PR	0.1	0.01	0.001	0.0001
QR	0.61	0.0601	0.006001	0.00060001
$\frac{QR}{PR}$	6.1	6.01	6.001	6.0001

Table 3: The gradient of the line $PQ, \frac{QR}{PR}$ seems to approach 6 as Q approaches P.

Observe that as Q gets closer to P the gradient of PQ seems to be getting nearer and nearer to 6.

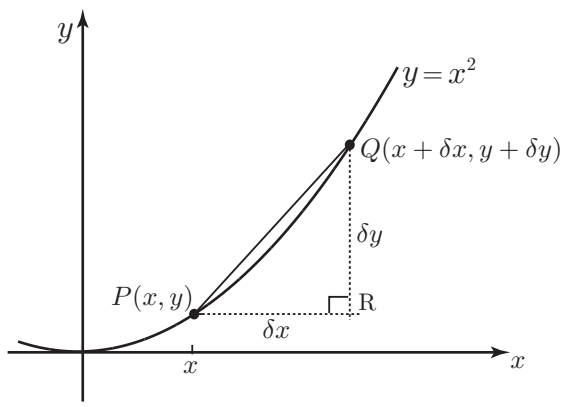

Figure 6. The graph of $y = x^2$. P is the point (x, y). Q is a nearby point.

We will now repeat the calculation for a general point P which has coordinates (x, y).

Point Q is chosen to be close to P on the curve. The x coordinate of Q is $x + \delta x$ where δx is the symbol we use for a small change, or small increment in x. The corresponding change in y is written as δy. So the coordinates of Q are $(x + \delta x, y + \delta y)$.

Because we are considering the graph of $y = x^2$, we know that $y + \delta y = (x + \delta x)^2$.
Squaring out the brackets:

$$\begin{aligned} y + \delta y &= (x + \delta x)^2 \\ &= x^2 + 2x(\delta x) + (\delta x)^2 \end{aligned}$$

But $y = x^2$ and so

$$\delta y = 2x(\delta x) + (\delta x)^2$$

So the gradient of PQ is

$$\begin{aligned} \frac{\delta y}{\delta x} &= \frac{2x(\delta x) + (\delta x)^2}{\delta x} \\ &= \frac{\delta x(2x + \delta x)}{\delta x} \\ &= 2x + \delta x \end{aligned}$$

 © mathcentre 2009

As we let δx become zero we are left with just $2x$, and this is the formula for the gradient of the tangent at P. We have a concise way of expressing the fact that we are letting δx approach zero. We write

$$\text{gradient of tangent} = \lim_{\delta x \to 0} \frac{\delta y}{\delta x} = \lim_{\delta x \to 0} (2x + \delta x) = 2x$$

'lim' stands for 'limit 'and we say that the limit, as δx tends to zero, of $2x + \delta x$ is $2x$. Note that when x has the value 3, $2x$ has the value 6, and so this general result agrees with the earlier result when we calculated the gradient at the point $P(3, 9)$.

We can do this calculation in the same way for lots of curves. We have a special symbol for the phrase

$$\lim_{\delta x \to 0} \frac{\delta y}{\delta x}$$

We write this as $\dfrac{\mathrm{d}y}{\mathrm{d}x}$ and say this as "dee y by dee x". This is also referred to as the **derivative** of y with respect to x.

Use of function notation

We often use function notation $y = f(x)$. Then, the point P has coordinates $(x, f(x))$. Point Q has coordinates $(x + \delta x, f(x + \delta x))$.

So, the change in y, that is δy is $f(x + \delta x) - f(x)$. Then,

$$\frac{\delta y}{\delta x} = \frac{f(x + \delta x) - f(x)}{\delta x}$$

So

$$\begin{aligned} \frac{dy}{dx} &= \lim_{\delta x \to 0} \frac{\delta y}{\delta x} \\ &= \lim_{\delta x \to 0} \frac{f(x + \delta x) - f(x)}{\delta x} \end{aligned}$$

This is the definition, for any function $y = f(x)$, of the derivative, $\dfrac{dy}{dx}$.

Key Point

Given $y = f(x)$, its derivative, or rate of change of y with respect to x is defined as

$$\frac{dy}{dx} = \lim_{\delta x \to 0} \frac{f(x + \delta x) - f(x)}{\delta x}$$

 © mathcentre 2009

Example

Suppose we want to differentiate the function $f(x) = \dfrac{1}{x}$ from first principles.

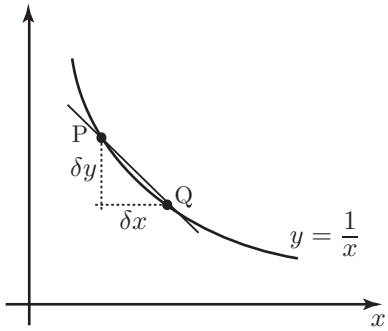

Figure 7. Graph of $y = \frac{1}{x}$.

A sketch of part of this graph is shown in Figure 7. We have marked point $P(x, f(x))$ and the neighbouring point $Q(x + \delta x, f(x + \delta x))$.

$$\begin{aligned}
\frac{\delta y}{\delta x} &= \frac{f(x+\delta x) - f(x)}{\delta x} \\
&= \frac{\frac{1}{x+\delta x} - \frac{1}{x}}{\delta x} \\
&= \frac{\frac{x-(x+\delta x)}{x(x+\delta x)}}{\delta x} \\
&= \frac{-\delta x}{x(x+\delta x)\delta x} \\
&= \frac{-1}{(x+\delta x)x}
\end{aligned}$$

In the limit as $\delta x \to 0$ this becomes

$$\frac{dy}{dx} = -\frac{1}{x^2}$$

So the derivative of $y = \dfrac{1}{x}$ with respect to x is $-\dfrac{1}{x^2}$.

 © **math**centre 2009